NOMBRE:

GUÍA N°7 DE EDUCACIÓN MATEMÁTICA

Números y valor posicional

1.-

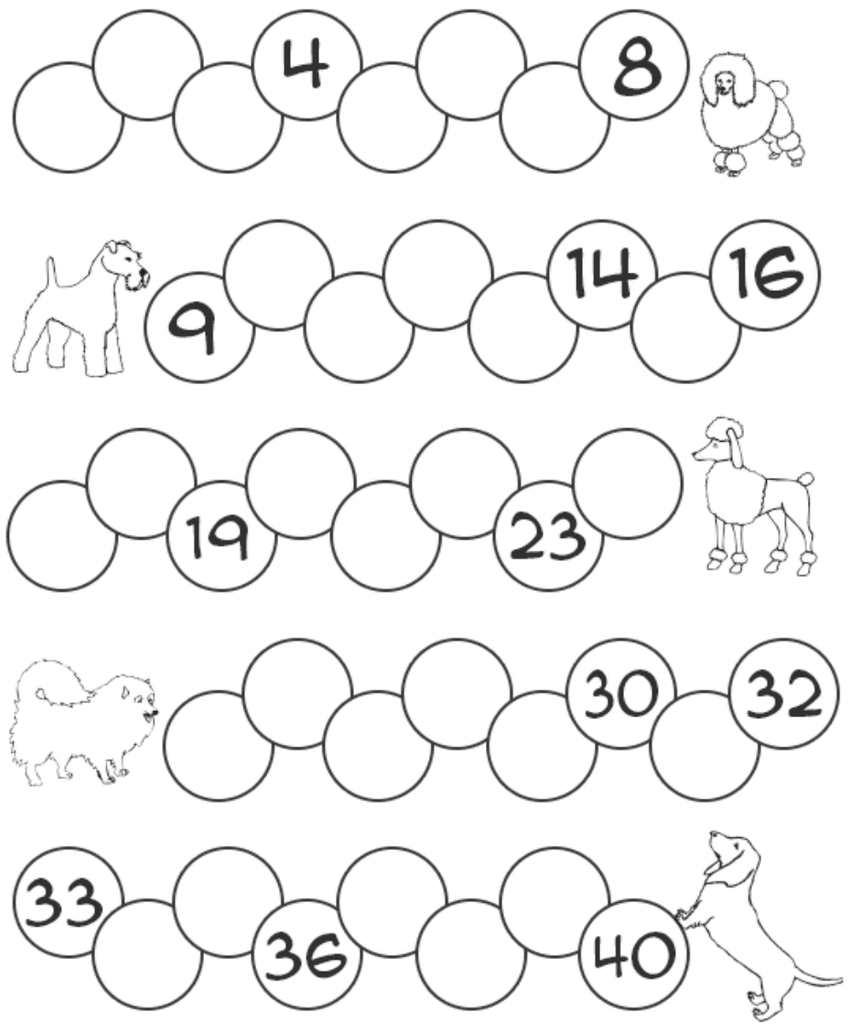

Completa la secuencia.

2.-

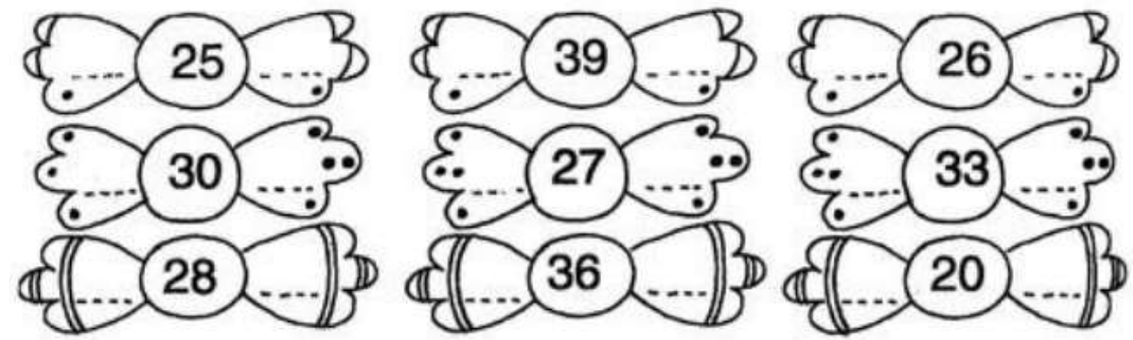

Escribe el antecesor y sucesor.

3.-

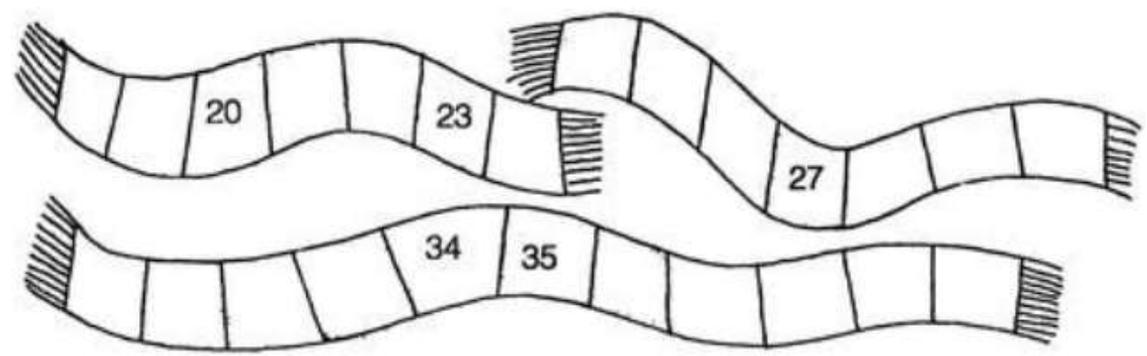

Completa las secuencias.

4.- Agrupa las manzanas en decenas y completa la tabla de valor posicional.

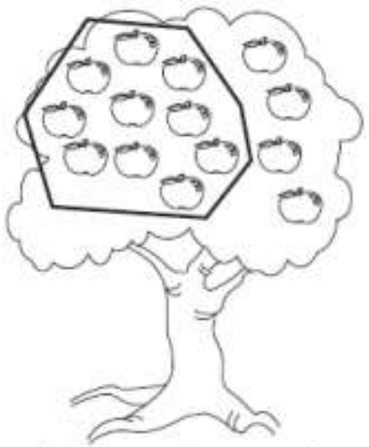

D	U
1	4

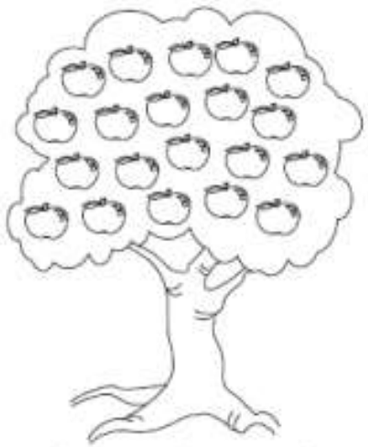

D	U

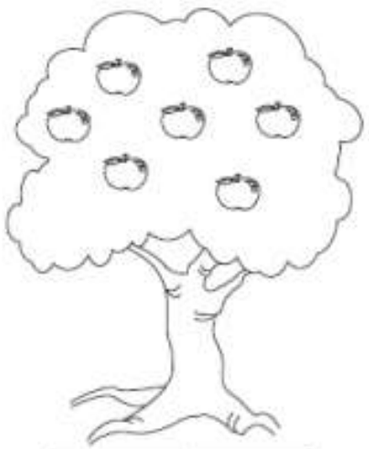

D	U

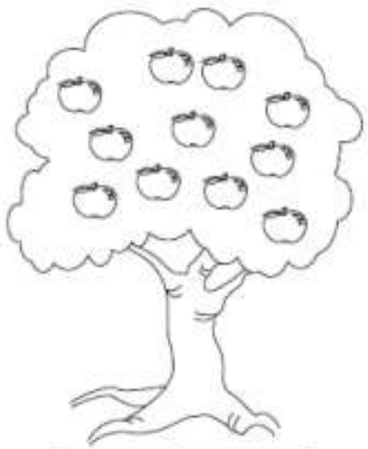

D	U

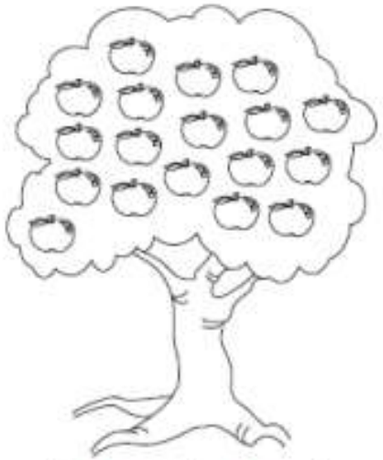

D	U

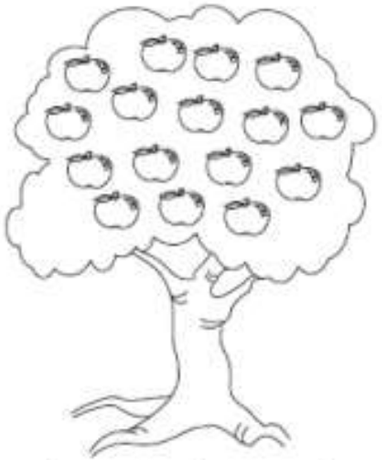

D	U

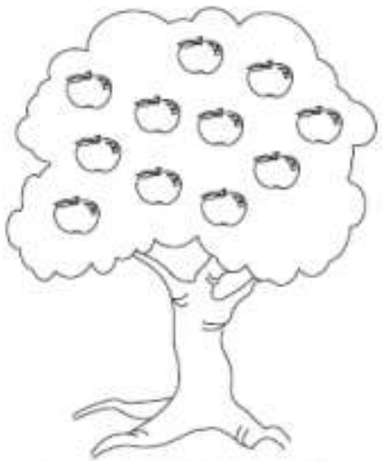

D	U

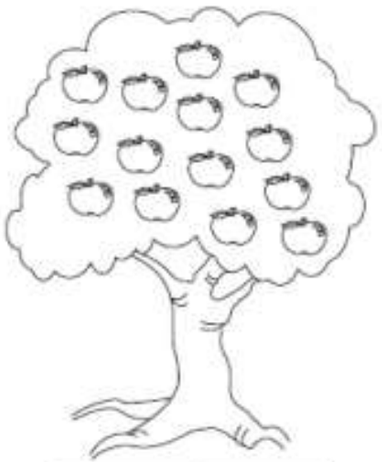

D	U